# REVIEW: Circle Graphs

Name _____

## Key Concept and Vocabulary

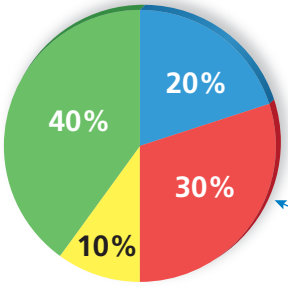


Percents add up to 100%.

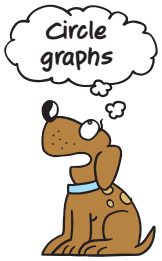


## Visual Model

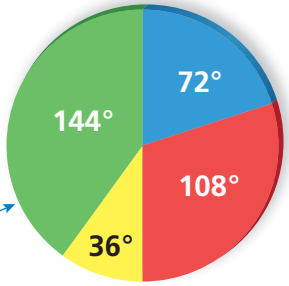


Degrees add up to 360°.

## Skill Example

**1.**

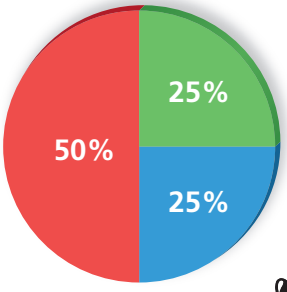

Data: 15, 15, 30

Angles:

$\frac{15}{60} = 25\%$ 25% of 360° is 90°.

$\frac{30}{60} = 50\%$ 50% of 360° is 180°.

## Application Example

**2.**

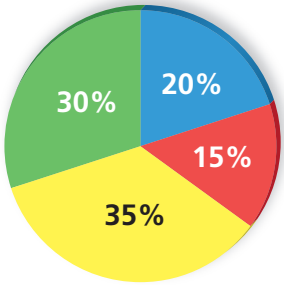

200 people were asked to name their favorite color. How many said blue?

20% of 200 = 40

40 people said "blue."

## PRACTICE MAKES *PURR*-FECT®

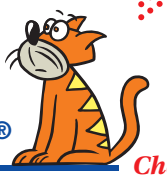

*Check your answers at BigIdeasMath.com.*

**Draw a circle graph for the data. Label each part of the graph.**

**3.**

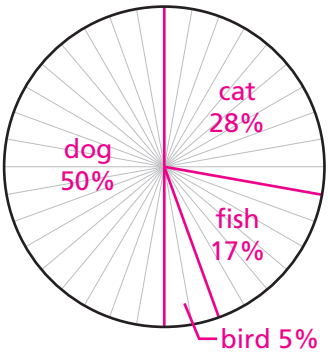

Favorite Pet: dog 9, cat 5, fish 3, bird 1

**4.**

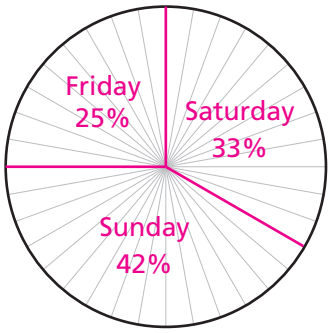

Favorite Day: Friday 9, Saturday 12, Sunday 15

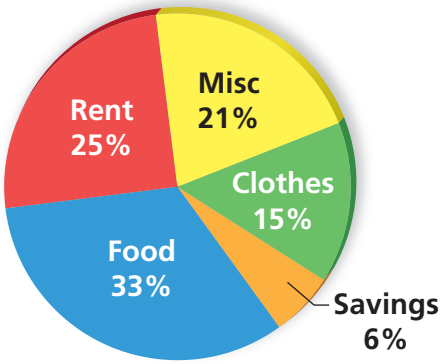

**BUDGET** **A family is making a monthly budget. The total take-home pay for a month is $2400.**

**5.** How much is budgeted for food? $792

**6.** How much is budgeted for miscellaneous? $504

**7.** How much is budgeted for rent? $600

**8.** How much is budgeted for clothes? $360

**9.** How much is budgeted for savings? $144

Copyright © Big Ideas Learning, LLC