REVIEW: Writing Fractions

Name _____

Key Concept and Vocabulary

one-fourth

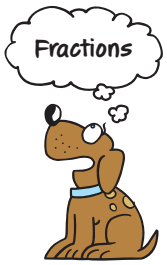

$\frac{1}{4}$ ← numerator ← denominator

Visual Model

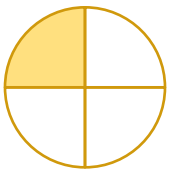

1 part shaded

4 equal parts in the whole

$\frac{1}{4}$

Skill Examples

1. 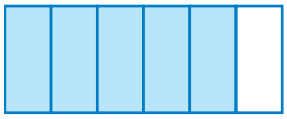 $\frac{5}{6}$

2. 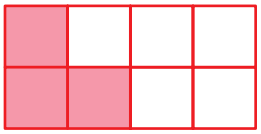 $\frac{3}{8}$

Application Example

3.

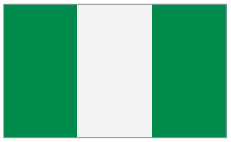

What fraction of the Nigerian flag is green?

2 parts green

3 equal parts in the whole

$\frac{2}{3}$ of the Nigerian flag is green.

PRACTICE MAKES *PURR*-FECT®

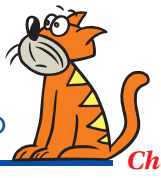

Check your answers at BigIdeasMath.com.

Write the fraction shown by the model.

4. 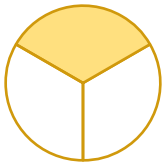 $\frac{1}{3}$

5. 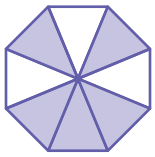 $\frac{5}{8}$

6. 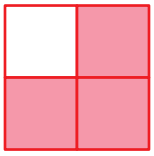 $\frac{3}{4}$

7. 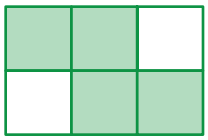 $\frac{4}{6}$

8. 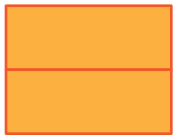 $\frac{2}{2}$

9. 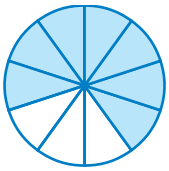 $\frac{7}{10}$

Shade the model to show the fraction.

10. $\frac{2}{5}$ 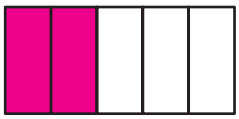

11. $\frac{1}{6}$ 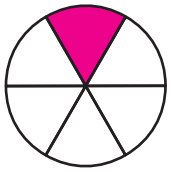

12. $\frac{7}{8}$ 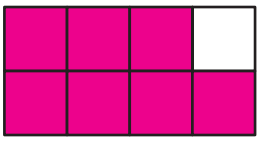

13. **SANDWICH** A sandwich is cut into 4 equal pieces. You eat 1 piece. What fraction of the sandwich is *not* eaten? $\frac{3}{4}$

14. **COLOR WHEEL** A color wheel is divided into equal parts. One part is yellow, 2 parts are red, 3 parts are green, and 4 parts are blue. What fraction of the color wheel is green? $\frac{3}{10}$

Copyright © Big Ideas Learning, LLC