REVIEW: Using Arrays

Name _____

Key Concept and Vocabulary

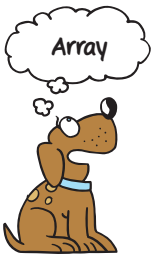

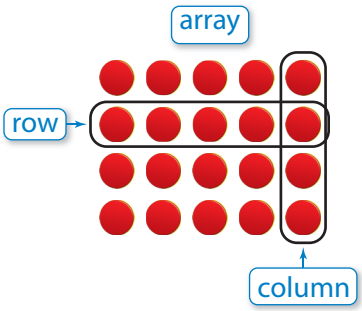

4 rows
5 columns
$5 + 5 + 5 + 5 = 20$
$4 \times 5 = 20$

number of rows — number in each row — total

Skill Example

1.

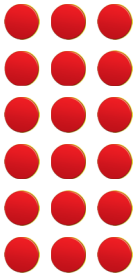

6 rows
3 columns
$3 + 3 + 3 + 3 + 3 + 3 = 18$
$6 \times 3 = 18$

Application Example

2.

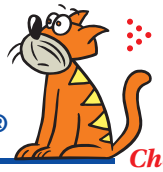

You have 8 rows of dominos with 7 dominos in each row. How many dominos do you have in all?

$7 + 7 + 7 + 7 + 7 + 7 + 7 + 7 = 56$

$8 \times 7 = 56$

There are 56 dominos.

PRACTICE MAKES *PURR*-FECT®

Check your answers at BigIdeasMath.com.

How many counters are there in all?

3.

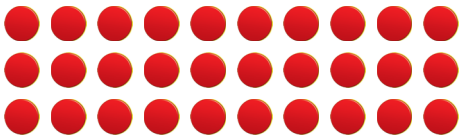

3 rows
10 columns
10 + 10 + 10 = 30
3 × 10 = 30

4.

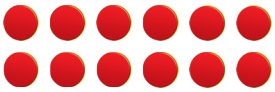

2 rows
6 columns
6 + 6 = 12
2 × 6 = 12

Draw an array to multiply.

5.

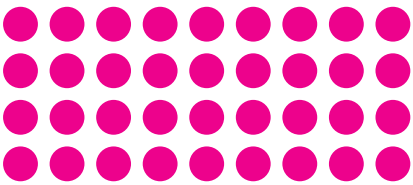

$4 \times 9 =$ 36

6.

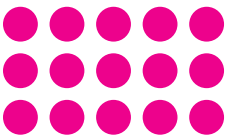

$3 \times 5 =$ 15

7. GARDEN A garden has 7 rows of 6 carrots each. How many carrots are there in all? 42 carrots

8. HIP HOP DANCE A hip hop dance team is arranged into 2 equal rows. There are 16 dancers in all. How many dancers are in each row? Explain. 8 dancers; There are 2 equal rows that sum to 16, and $8 + 8 = 16$. So, each row has 8 dancers.

Copyright © Big Ideas Learning, LLC