2 Rational Numbers

2.1 Rational Numbers

2.2 Adding Rational Numbers

2.3 Subtracting Rational Numbers

2.4 Multiplying and Dividing Rational Numbers

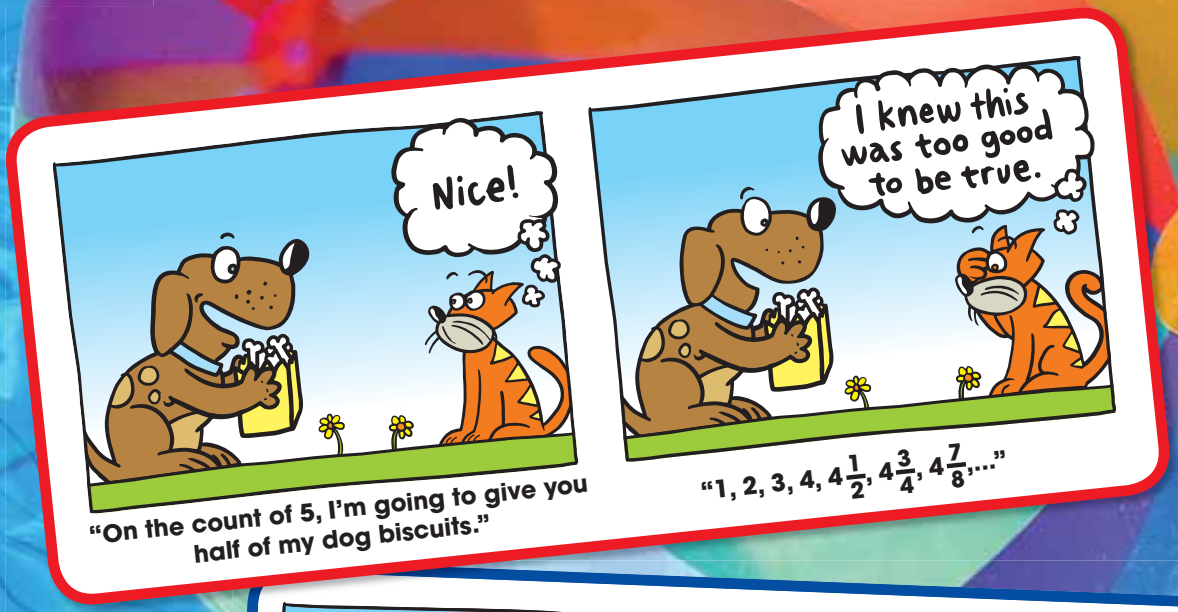

"On the count of 5, I'm going to give you half of my dog biscuits."

"1, 2, 3, 4, $4\frac{1}{2}$, $4\frac{3}{4}$, $4\frac{7}{8}$,..."

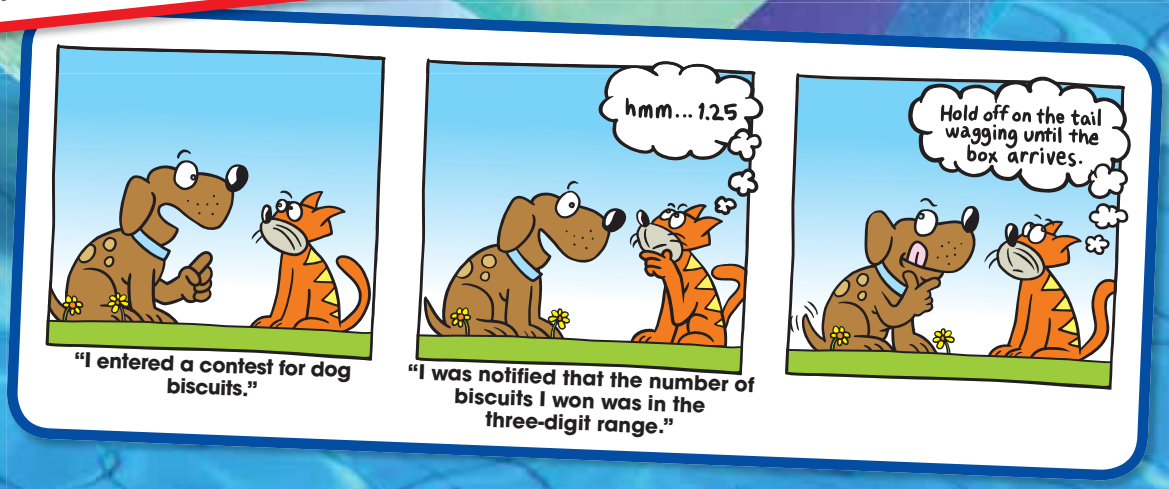

"I entered a contest for dog biscuits."

"I was notified that the number of biscuits I won was in the three-digit range."

What You Learned Before

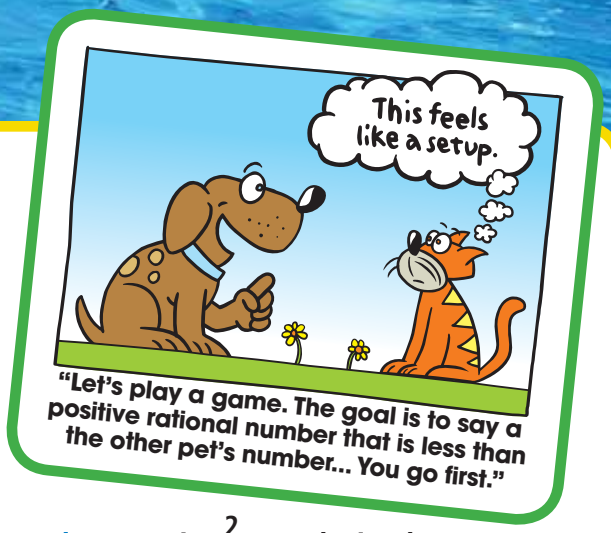

"Let's play a game. The goal is to say a positive rational number that is less than the other pet's number... You go first."

Writing Decimals and Fractions

Example 1 Write 0.37 as a fraction.

$$0.37 = \frac{37}{100}$$

Example 2 Write $\frac{2}{5}$ as a decimal.

$$\frac{2}{5} = \frac{2 \cdot 2}{5 \cdot 2} = \frac{4}{10} = 0.4$$

Try It Yourself

Write the decimal as a fraction or the fraction as a decimal.

1. 0.51 **2.** 0.731 **3.** $\frac{3}{5}$ **4.** $\frac{7}{8}$

Adding and Subtracting Fractions

Example 3 Find $\frac{1}{3} + \frac{1}{5}$.

$$\frac{1}{3} + \frac{1}{5} = \frac{1 \cdot 5}{3 \cdot 5} + \frac{1 \cdot 3}{5 \cdot 3}$$
$$= \frac{5}{15} + \frac{3}{15}$$
$$= \frac{8}{15}$$

Example 4 Find $\frac{1}{4} - \frac{2}{9}$.

$$\frac{1}{4} - \frac{2}{9} = \frac{1 \cdot 9}{4 \cdot 9} - \frac{2 \cdot 4}{9 \cdot 4}$$
$$= \frac{9}{36} - \frac{8}{36}$$
$$= \frac{1}{36}$$

Multiplying and Dividing Fractions

Example 5 Find $\frac{5}{6} \cdot \frac{3}{4}$.

$$\frac{5}{6} \cdot \frac{3}{4} = \frac{5 \cdot \cancel{3}^{1}}{\cancel{6}_{2} \cdot 4}$$
$$= \frac{5}{8}$$

Example 6 Find $\frac{2}{3} \div \frac{9}{10}$.

$$\frac{2}{3} \div \frac{9}{10} = \frac{2}{3} \cdot \frac{10}{9}$$
$$= \frac{2 \cdot 10}{3 \cdot 9}$$
$$= \frac{20}{27}$$

Multiply by the reciprocal of the divisor.

Try It Yourself

Evaluate the expression.

5. $\frac{1}{4} + \frac{13}{20}$ **6.** $\frac{14}{15} - \frac{1}{3}$ **7.** $\frac{3}{7} \cdot \frac{9}{10}$ **8.** $\frac{4}{5} \div \frac{16}{17}$

2.1 Rational Numbers

Essential Question How can you use a number line to order rational numbers?

The Meaning of a Word • Rational

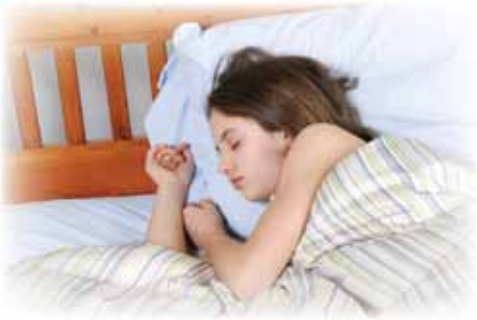

The word **rational** comes from the word *ratio*. Recall that you can write a ratio using fraction notation.

If you sleep for 8 hours in a day, then the ratio of your sleeping time to the total hours in a day can be written as $\frac{8\text{ h}}{24\text{ h}}$.

A **rational number** is a number that can be written as the ratio of two integers.

$2 = \frac{2}{1}$ $\quad -3 = \frac{-3}{1}$ $\quad -\frac{1}{2} = \frac{-1}{2}$ $\quad 0.25 = \frac{1}{4}$

1 ACTIVITY: Ordering Rational Numbers

Work in groups of five. Order the numbers from least to greatest.

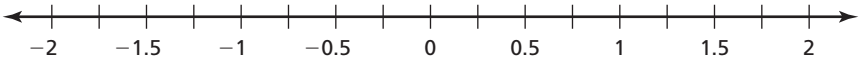

- Use masking tape and a marker to make a number line on the floor similar to the one shown.

- Write the numbers on pieces of paper. Then each person should choose one.
- Stand on the location of your number on the number line.
- Use your positions to order the numbers from least to greatest.

a. $-0.5, 1.25, -\frac{1}{3}, 0.5, -\frac{5}{3}$

b. $-\frac{7}{4}, 1.1, \frac{1}{2}, -\frac{1}{10}, -1.3$

c. $-1.4, -\frac{3}{5}, \frac{9}{2}, \frac{1}{4}, 0.9$

d. $\frac{5}{4}, 0.75, -\frac{5}{4}, -0.8, -1.1$

Rational Numbers

In this lesson, you will

- understand that a rational number is an integer divided by an integer.
- convert rational numbers to decimals.

2 ACTIVITY: The Game of Math Card War

Math Practice

Consider Similar Problems

What are some ways to determine which number is greater?

Preparation:

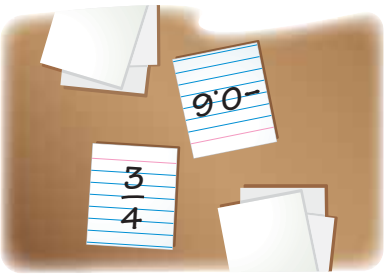

- Cut index cards to make 40 playing cards.
- Write each number in the table on a card.

To Play:

- Play with a partner.
- Deal 20 cards to each player facedown.
- Each player turns one card faceup. The player with the greater number wins. The winner collects both cards and places them at the bottom of his or her cards.
- Suppose there is a tie. Each player lays three cards facedown, then a new card faceup. The player with the greater of these new cards wins. The winner collects all ten cards and places them at the bottom of his or her cards.
- Continue playing until one player has all the cards. This player wins the game.

$-\frac{3}{2}$	$\frac{3}{10}$	$-\frac{3}{4}$	-0.6	1.25	-0.15	$\frac{5}{4}$	$\frac{3}{5}$	-1.6	-0.3
$\frac{3}{20}$	$\frac{8}{5}$	-1.2	$\frac{19}{10}$	0.75	-1.5	$-\frac{6}{5}$	$-\frac{3}{5}$	1.2	0.3
1.5	1.9	-0.75	-0.4	$\frac{3}{4}$	$-\frac{5}{4}$	-1.9	$\frac{2}{5}$	$-\frac{3}{20}$	$-\frac{19}{10}$
$\frac{6}{5}$	$-\frac{3}{10}$	1.6	$-\frac{2}{5}$	0.6	0.15	$\frac{3}{2}$	-1.25	0.4	$-\frac{8}{5}$

What Is Your Answer?

3. **IN YOUR OWN WORDS** How can you use a number line to order rational numbers? Give an example.

The numbers are in order from least to greatest. Fill in the blank spaces with rational numbers.

4. $-\frac{1}{2}$, ____, $\frac{1}{3}$, ____, $\frac{7}{5}$, ____

5. $-\frac{5}{2}$, ____, -1.9, ____, $-\frac{2}{3}$, ____

6. $-\frac{1}{3}$, ____, -0.1, ____, $\frac{4}{5}$, ____

7. -3.4, ____, -1.5, ____, 2.2, ____

Practice Use what you learned about ordering rational numbers to complete Exercises 28–30 on page 48.

2.1 Lesson

Check It Out
Lesson Tutorials
BigIdeasMath.com

Key Vocabulary
rational number, *p. 46*
terminating decimal, *p. 46*
repeating decimal, *p. 46*

Key Idea

Rational Numbers

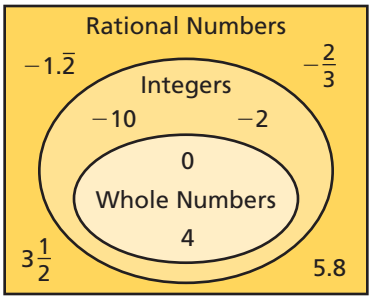

A **rational number** is a number that can be written as $\frac{a}{b}$ where a and b are integers and $b \neq 0$.

Because you can divide any integer by any nonzero integer, you can use long division to write fractions and mixed numbers as decimals. These decimals are also rational numbers and will either *terminate* or *repeat*.

A **terminating decimal** is a decimal that ends.

$1.5, -0.25, 10.625$

A **repeating decimal** is a decimal that has a pattern that repeats.

$-1.333\ldots = -1.\overline{3}$

$0.151515\ldots = 0.\overline{15}$

Use *bar notation* to show which of the digits repeat.

EXAMPLE 1 Writing Rational Numbers as Decimals

a. Write $-2\frac{1}{4}$ as a decimal.

Notice that $-2\frac{1}{4} = -\frac{9}{4}$.

Divide 9 by 4.

$$\begin{array}{r} 2.25 \\ 4\overline{)9.00} \\ -\ 8 \\ 1\ 0 \\ -\ 8 \\ 20 \\ -\ 20 \\ 0 \end{array}$$

The remainder is 0. So, it is a terminating decimal.

So, $-2\frac{1}{4} = -2.25$.

b. Write $\frac{5}{11}$ as a decimal.

Divide 5 by 11.

$$\begin{array}{r} 0.4545 \\ 11\overline{)5.0000} \\ -\ 4\ 4 \\ 60 \\ -\ 55 \\ 50 \\ -\ 44 \\ 60 \\ -\ 55 \\ 5 \end{array}$$

The remainder repeats. So, it is a repeating decimal.

So, $\frac{5}{11} = 0.\overline{45}$.

On Your Own

Now You're Ready
Exercises 11–18

Write the rational number as a decimal.

1. $-\frac{6}{5}$ **2.** $-7\frac{3}{8}$ **3.** $-\frac{3}{11}$ **4.** $1\frac{5}{27}$

Multi-Language Glossary at BigIdeasMath.com

EXAMPLE 2 Writing a Decimal as a Fraction

Write −0.26 as a fraction in simplest form.

Study Tip

If p and q are integers, then $-\frac{p}{q} = \frac{-p}{q} = \frac{p}{-q}$.

$$-0.26 = -\frac{26}{100}$$

Write the digits after the decimal point in the numerator.

The last digit is in the hundredths place. So, use 100 in the denominator.

$$= -\frac{13}{50}$$

Simplify.

On Your Own

Now You're Ready
Exercises 20–27

Write the decimal as a fraction or a mixed number in simplest form.

5. -0.7 **6.** 0.125 **7.** -3.1 **8.** -10.25

EXAMPLE 3 Ordering Rational Numbers

Creature	Elevation (kilometers)
Anglerfish	$-\frac{13}{10}$
Squid	$-2\frac{1}{5}$
Shark	$-\frac{2}{11}$
Whale	-0.8

The table shows the elevations of four sea creatures relative to sea level. Which of the sea creatures are deeper than the whale? Explain.

Write each rational number as a decimal.

$$-\frac{13}{10} = -1.3$$

$$-2\frac{1}{5} = -2.2$$

$$-\frac{2}{11} = -0.\overline{18}$$

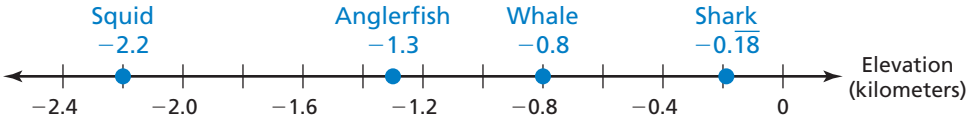

Then graph each decimal on a number line.

Both −2.2 and −1.3 are less than −0.8. So, the squid and the anglerfish are deeper than the whale.

On Your Own

Now You're Ready
Exercises 28–33

9. WHAT IF? The elevation of a dolphin is $-\frac{1}{10}$ kilometer. Which of the sea creatures in Example 3 are deeper than the dolphin? Explain.

2.1 Exercises

Check It Out
Help with Homework
BigIdeasMath.com

Vocabulary and Concept Check

1. **VOCABULARY** Is the quotient of two integers always a rational number? Explain.
2. **WRITING** Are all terminating and repeating decimals rational numbers? Explain.

Tell whether the number belongs to each of the following number sets: *rational numbers, integers, whole numbers.*

3. -5
4. $-2.1\overline{6}$
5. 12
6. 0

Tell whether the decimal is *terminating* or *repeating*.

7. $-0.4848\ldots$
8. -0.151
9. 72.72
10. $-5.2\overline{36}$

Practice and Problem Solving

Write the rational number as a decimal.

1 11. $\frac{7}{8}$
12. $\frac{1}{11}$
13. $-\frac{7}{9}$
14. $-\frac{17}{40}$
15. $1\frac{5}{6}$
16. $-2\frac{17}{18}$
17. $-5\frac{7}{12}$
18. $8\frac{15}{22}$

19. **ERROR ANALYSIS** Describe and correct the error in writing the rational number as a decimal.

$$-\frac{7}{11} = -0.6\overline{3}$$

Write the decimal as a fraction or a mixed number in simplest form.

2 20. -0.9
21. 0.45
22. -0.258
23. -0.312
24. -2.32
25. -1.64
26. 6.012
27. -12.405

Order the numbers from least to greatest.

3 28. $-\frac{3}{4}, 0.5, \frac{2}{3}, -\frac{7}{3}, 1.2$
29. $\frac{9}{5}, -2.5, -1.1, -\frac{4}{5}, 0.8$
30. $-1.4, -\frac{8}{5}, 0.6, -0.9, \frac{1}{4}$
31. $2.1, -\frac{6}{10}, -\frac{9}{4}, -0.75, \frac{5}{3}$
32. $-\frac{7}{2}, -2.8, -\frac{5}{4}, \frac{4}{3}, 1.3$
33. $-\frac{11}{5}, -2.4, 1.6, \frac{15}{10}, -2.25$

34. **COINS** You lose one quarter, two dimes, and two nickels.
    a. Write the amount as a decimal.
    b. Write the amount as a fraction in simplest form.

35. **HIBERNATION** A box turtle hibernates in sand at $-1\frac{5}{8}$ feet. A spotted turtle hibernates at $-1\frac{16}{25}$ feet. Which turtle is deeper?

Copy and complete the statement using <, >, or =.

36. -2.2 ☐ -2.42

37. -1.82 ☐ -1.81

38. $\frac{15}{8}$ ☐ $1\frac{7}{8}$

39. $-4\frac{6}{10}$ ☐ -4.65

40. $-5\frac{3}{11}$ ☐ $-5.\overline{2}$

41. $-2\frac{13}{16}$ ☐ $-2\frac{11}{14}$

42. **OPEN-ENDED** Find one terminating decimal and one repeating decimal between $-\frac{1}{2}$ and $-\frac{1}{3}$.

Player	Hits	At Bats
Eva	42	90
Michelle	38	80

43. **SOFTBALL** In softball, a batting average is the number of hits divided by the number of times at bat. Does Eva or Michelle have the higher batting average?

44. **PROBLEM SOLVING** You miss 3 out of 10 questions on a science quiz and 4 out of 15 questions on a math quiz. Which quiz has a higher percent of correct answers?

45.

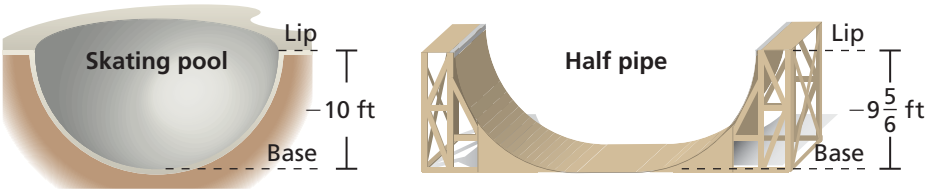

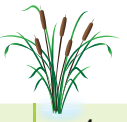

SKATING Is the half pipe deeper than the skating pool? Explain.

46. **ENVIRONMENT** The table shows the changes from the average water level of a pond over several weeks. Order the numbers from least to greatest.

Week	1	2	3	4
Change (inches)	$-\frac{7}{5}$	$-1\frac{5}{11}$	-1.45	$-1\frac{91}{200}$

47. Critical Thinking Given: a and b are integers.

a. When is $-\frac{1}{a}$ positive?

b. When is $\frac{1}{ab}$ positive?

Fair Game Review What you learned in previous grades & lessons

Add or subtract. *(Skills Review Handbook)*

48. $\frac{3}{5} + \frac{2}{7}$

49. $\frac{9}{10} - \frac{2}{3}$

50. $8.79 - 4.07$

51. $11.81 + 9.34$

52. **MULTIPLE CHOICE** In one year, a company has a profit of −$2 million. In the next year, the company has a profit of $7 million. How much more profit did the company make the second year? *(Section 1.3)*

Ⓐ $2 million Ⓑ $5 million Ⓒ $7 million Ⓓ $9 million

2.2 Adding Rational Numbers

Essential Question How can you use what you know about adding integers to add rational numbers?

1 ACTIVITY: Adding Rational Numbers

Work with a partner. Use a number line to find the sum.

a.

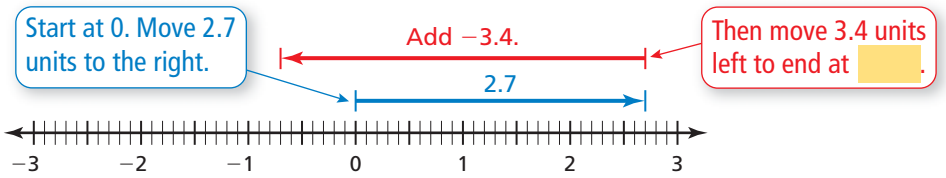

$2.7 + (-3.4)$

So, $2.7 + (-3.4) =$ ____.

b. $1.3 + (-1.5)$

c. $-2.1 + 0.8$

d. $-1\frac{1}{4} + \frac{3}{4}$

e. $\frac{3}{10} + \left(-\frac{3}{10}\right)$

2 ACTIVITY: Adding Rational Numbers

Work with a partner. Use a number line to find the sum.

a.

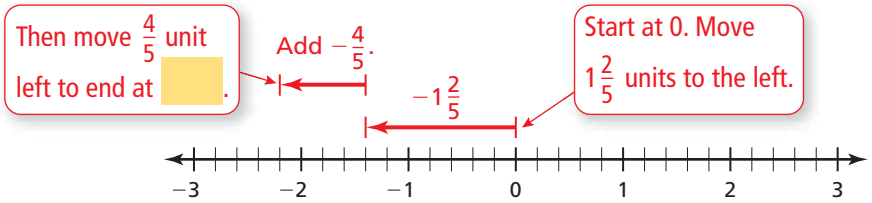

$-1\frac{2}{5} + \left(-\frac{4}{5}\right)$

So, $-1\frac{2}{5} + \left(-\frac{4}{5}\right) =$ ____.

b. $-\frac{7}{10} + \left(-1\frac{7}{10}\right)$

c. $-1\frac{2}{3} + \left(-1\frac{1}{3}\right)$

d. $-0.4 + (-1.9)$

e. $-2.3 + (-0.6)$

Rational Numbers

In this lesson, you will

- add rational numbers.
- solve real-life problems.

3 ACTIVITY: Writing Expressions

Work with a partner. Write the addition expression shown. Then find the sum.

Math Practice

Use Operations

What operation is represented in each number line? How does this help you write an expression?

a.

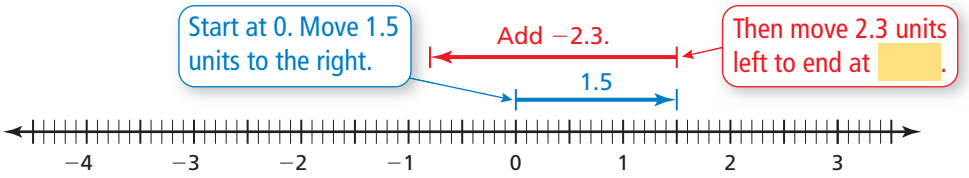

b.

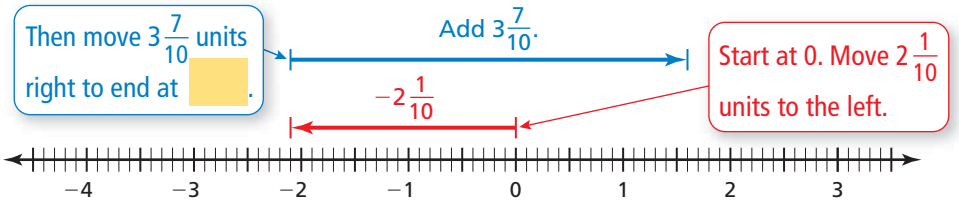

c.

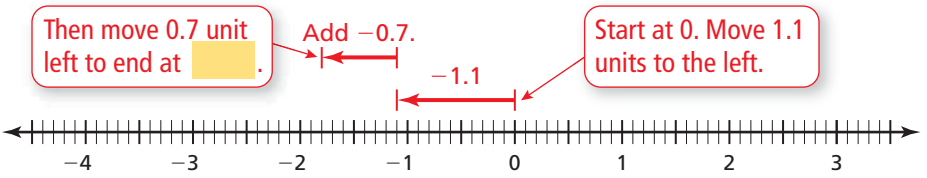

What Is Your Answer?

4. IN YOUR OWN WORDS How can you use what you know about adding integers to add rational numbers?

PUZZLE Find a path through the table so that the numbers add up to the sum. You can move horizontally or vertically.

5. Sum: $\frac{3}{4}$

Start →

$\frac{1}{2}$	$\frac{2}{3}$	$-\frac{5}{7}$
$-\frac{1}{8}$	$-\frac{3}{4}$	$\frac{1}{3}$

← End

6. Sum: -0.07

Start →

2.43	1.75	−0.98
−1.09	3.47	−4.88

← End

Practice Use what you learned about adding rational numbers to complete Exercises 4–6 on page 54.

2.2 Lesson

Check It Out
Lesson Tutorials
BigIdeasMath.com

Key Idea

Adding Rational Numbers

Words To add rational numbers, use the same rules for signs as you used for integers.

Numbers $-\frac{1}{3} + \frac{1}{6} = \frac{-2}{6} + \frac{1}{6} = \frac{-2+1}{6} = \frac{-1}{6} = -\frac{1}{6}$

EXAMPLE 1 Adding Rational Numbers

Find $-\frac{8}{3} + \frac{5}{6}$. **Estimate** $-3 + 1 = -2$

$-\frac{8}{3} + \frac{5}{6} = \frac{-16}{6} + \frac{5}{6}$ Rewrite using the LCD (least common denominator).

$= \frac{-16+5}{6}$ Write the sum of the numerators over the common denominator.

$= \frac{-11}{6}$ Add.

$= -1\frac{5}{6}$ Write the improper fraction as a mixed number.

The sum is $-1\frac{5}{6}$. **Reasonable?** $-1\frac{5}{6} \approx -2$ ✓

Study Tip

In Example 1, notice how $-\frac{8}{3}$ is written as $-\frac{8}{3} = \frac{-8}{3} = \frac{-16}{6}$.

EXAMPLE 2 Adding Rational Numbers

Find $-4.05 + 7.62$.

$-4.05 + 7.62 = 3.57$ $|7.62| > |-4.05|$. So, subtract $|-4.05|$ from $|7.62|$.

Use the sign of 7.62.

The sum is 3.57.

On Your Own

Now You're Ready
Exercises 4–12

Add.

1. $-\frac{7}{8} + \frac{1}{4}$
2. $-6\frac{1}{3} + \frac{20}{3}$
3. $2 + \left(-\frac{7}{2}\right)$
4. $-12.5 + 15.3$
5. $-8.15 + (-4.3)$
6. $0.65 + (-2.75)$

EXAMPLE 3 Evaluating Expressions

Evaluate $2x + y$ when $x = \frac{1}{4}$ and $y = -\frac{3}{2}$.

$$2x + y = 2\left(\frac{1}{4}\right) + \left(-\frac{3}{2}\right)$$ Substitute $\frac{1}{4}$ for x and $-\frac{3}{2}$ for y.

$$= \frac{1}{2} + \left(\frac{-3}{2}\right)$$ Multiply.

$$= \frac{1 + (-3)}{2}$$ Write the sum of the numerators over the common denominator.

$$= -1$$ Simplify.

EXAMPLE 4 Real-Life Application

Year	Profit (billions of dollars)
2008	−1.7
2009	−4.75
2010	1.7
2011	0.85
2012	3.6

The table shows the annual profits (in billions of dollars) of a financial company from 2008 to 2012. Positive numbers represent *gains*, and negative numbers represent *losses*. Which statement describes the profit over the five-year period?

Ⓐ gain of \$0.3 billion Ⓑ gain of \$30 million

Ⓒ loss of \$3 million Ⓓ loss of \$300 million

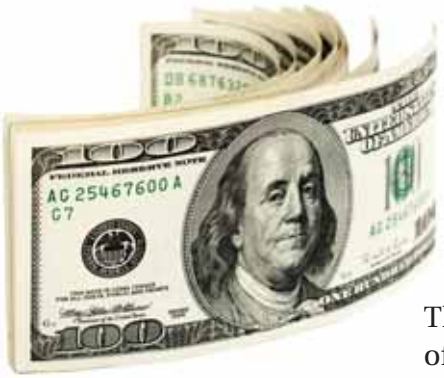

To determine whether there was a gain or a loss, find the sum of the profits.

five-year profit $= -1.7 + (-4.75) + 1.7 + 0.85 + 3.6$ Write the sum.

$= -1.7 + 1.7 + (-4.75) + 0.85 + 3.6$ Comm. Prop. of Add.

$= 0 + (-4.75) + 0.85 + 3.6$ Additive Inv. Prop.

$= -4.75 + 0.85 + 3.6$ Add. Prop. of Zero

$= -3.9 + 3.6$ Add -4.75 and 0.85.

$= -0.3$ Add -3.9 and 3.6.

The five-year profit is −\$0.3 billion. So, the company has a five-year loss of \$0.3 billion, or \$300 million.

The correct answer is Ⓓ.

On Your Own

Now You're Ready
Exercises 15–17

Evaluate the expression when $a = \frac{1}{2}$ and $b = -\frac{5}{2}$.

7. $b + 4a$ **8.** $|a + b|$

9. WHAT IF? In Example 4, the 2013 profit is \$1.07 billion. State the company's gain or loss over the six-year period in millions of dollars.

2.2 Exercises

Check It Out
Help with Homework
BigIdeasMath.com

Vocabulary and Concept Check

1. **WRITING** Explain how to find the sum $-8.46 + 5.31$.

2. **OPEN-ENDED** Write an addition expression using fractions that equals $-\frac{1}{2}$.

3. **DIFFERENT WORDS, SAME QUESTION** Which is different? Find "both" answers.

Add -4.5 and 3.5.	What is the distance between -4.5 and 3.5?
What is -4.5 increased by 3.5?	Find the sum of -4.5 and 3.5.

Practice and Problem Solving

Add. Write fractions in simplest form.

1 2 **4.** $\frac{11}{12} + \left(-\frac{7}{12}\right)$ **5.** $-1\frac{1}{5} + \left(-\frac{3}{5}\right)$ **6.** $-4.2 + 3.3$

7. $-\frac{9}{14} + \frac{2}{7}$ **8.** $4 + \left(-1\frac{2}{3}\right)$ **9.** $\frac{15}{4} + \left(-4\frac{1}{3}\right)$

10. $-3.1 + (-0.35)$ **11.** $12.48 + (-10.636)$ **12.** $20.25 + (-15.711)$

ERROR ANALYSIS **Describe and correct the error in finding the sum.**

13.

$$\begin{array}{r} -3.7 \\ +\ (-0.25) \\ \hline -0.62 \end{array}$$

14.

$$-\frac{5}{8} + \frac{1}{8} = \frac{-5+1}{8} = \frac{-6}{8} = -\frac{3}{4}$$

Evaluate the expression when $x = \frac{1}{3}$ and $y = -\frac{7}{4}$.

3 **15.** $x + y$ **16.** $3x + y$ **17.** $-x + |y|$

18. **BANKING** Your bank account balance is –\$20.85. You deposit \$15.50. What is your new balance?

19.

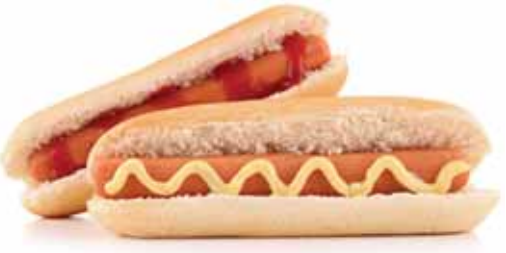

HOT DOGS You eat $\frac{3}{10}$ of a pack of hot dogs. Your friend eats $\frac{1}{5}$ of the pack of hot dogs. What fraction of the pack of hot dogs do you and your friend eat?

Add. Write fractions in simplest form.

20. $6 + \left(-4\frac{3}{4}\right) + \left(-2\frac{1}{8}\right)$

21. $-5\frac{2}{3} + 3\frac{1}{4} + \left(-7\frac{1}{3}\right)$

22.

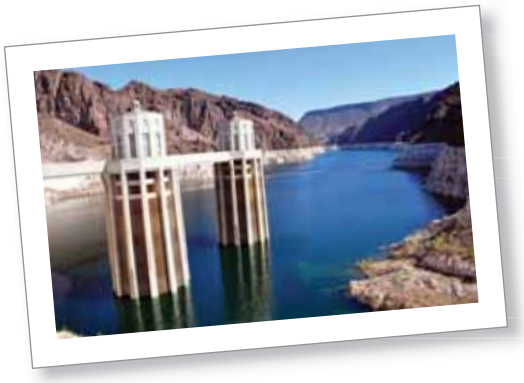

$10.9 + (-15.6) + 2.1$

23. **NUMBER SENSE** When is the sum of two negative mixed numbers an integer?

24. **WRITING** You are adding two rational numbers with different signs. How can you tell if the sum will be *positive*, *negative*, or *zero*?

25. **RESERVOIR** The table at the left shows the water level (in inches) of a reservoir for three months compared to the yearly average. Is the water level for the three-month period greater than or less than the yearly average? Explain.

June	July	August
$-2\frac{1}{8}$	$1\frac{1}{4}$	$-\frac{9}{16}$

26. **BREAK EVEN** The table at the right shows the annual profits (in thousands of dollars) of a county fair from 2008 to 2012. What must the 2012 profit be (in hundreds of dollars) to break even over the five-year period?

Year	Profit (thousands of dollars)
2008	2.5
2009	1.75
2010	−3.3
2011	−1.4
2012	?

27. **REASONING** Is $|a + b| = |a| + |b|$ for all rational numbers a and b? Explain.

28. Repeated Reasoning Evaluate the expression.

$$\frac{19}{20} + \left(\frac{-18}{20}\right) + \frac{17}{20} + \left(\frac{-16}{20}\right) + \cdots + \left(\frac{-4}{20}\right) + \frac{3}{20} + \left(\frac{-2}{20}\right) + \frac{1}{20}$$

Fair Game Review What you learned in previous grades & lessons

Identify the property. Then simplify. *(Skills Review Handbook)*

29. $8 + (-3) + 2 = 8 + 2 + (-3)$

30. $2 \cdot (4.5 \cdot 9) = (2 \cdot 4.5) \cdot 9$

31. $\frac{1}{4} + \left(\frac{3}{4} + \frac{1}{8}\right) = \left(\frac{1}{4} + \frac{3}{4}\right) + \frac{1}{8}$

32. $\frac{3}{7} \cdot \frac{4}{5} \cdot \frac{14}{27} = \frac{3}{7} \cdot \frac{14}{27} \cdot \frac{4}{5}$

33. **MULTIPLE CHOICE** The regular price of a photo album is \$18. You have a coupon for 15% off. How much is the discount? *(Skills Review Handbook)*

(A) \$2.70 (B) \$3 (C) \$15 (D) \$15.30

2 Study Help

Check It Out
Graphic Organizer
BigIdeasMath.com

You can use a **process diagram** to show the steps involved in a procedure. Here is an example of a process diagram for adding rational numbers.

Adding rational numbers

with the same sign

Add the absolute values of the rational numbers.

Write the sum by using the common sign.

Example

$-5.5 + (-6.9)$

Because the numbers have the same sign, add $|-5.5|$ and $|-6.9|$.

$-5.5 + (-6.9) = -12.4$

Use the common sign.

with different signs

Subtract the lesser absolute value from the greater absolute value.

Write the sum by using the sign of the rational number with the greater absolute value.

Example

$-5.5 + 6.9$

Because the numbers have different signs, subtract $|-5.5|$ from $|6.9|$.

$-5.5 + 6.9 = 1.4$

Use the sign of 6.9.

On Your Own

Make a process diagram with examples to help you study the topic.

1. writing rational numbers as decimals

After you complete this chapter, make process diagrams with examples for the following topics.

2. subtracting rational numbers
3. multiplying rational numbers
4. dividing rational numbers

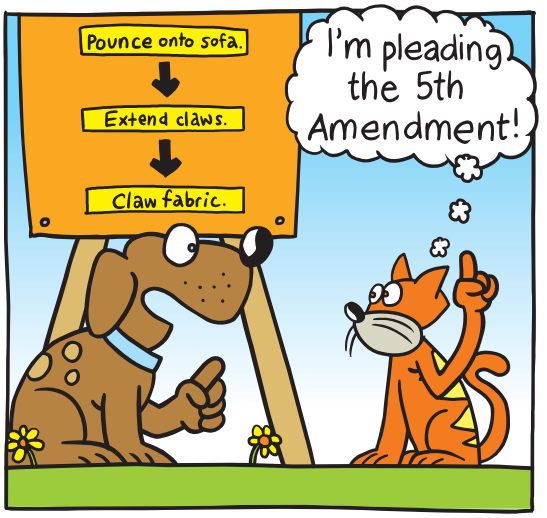

"Does this process diagram accurately show how a cat claws furniture?"

2.1–2.2 Quiz

Check It Out
Progress Check
BigIdeasMath.com

Write the rational number as a decimal. *(Section 2.1)*

1. $-\frac{3}{20}$

2. $-\frac{11}{6}$

Write the decimal as a fraction or a mixed number in simplest form. *(Section 2.1)*

3. -0.325

4. -1.28

Order the numbers from least to greatest. *(Section 2.1)*

5. $-\frac{1}{3}, -0.2, \frac{5}{3}, 0.4, 1.3$

6. $-\frac{4}{3}, -1.2, 0.3, \frac{4}{9}, -0.8$

Add. Write fractions in simplest form. *(Section 2.2)*

7. $-\frac{4}{5} + \left(-\frac{3}{8}\right)$

8. $-\frac{13}{6} + \frac{7}{12}$

9. $-5.8 + 2.6$

10. $-4.28 + (-2.56)$

Evaluate the expression when $x = \frac{3}{4}$ and $y = -\frac{1}{2}$. *(Section 2.2)*

11. $x + y$

12. $2x + y$

13. $x + |y|$

14. $|-x + y|$

15. **STOCK** The value of Stock A changes $-\$3.68$, and the value of Stock B changes $-\$3.72$. Which stock has the greater loss? Explain. *(Section 2.1)*

16. **LEMONADE** You drink $\frac{2}{7}$ of a pitcher of lemonade. Your friend drinks $\frac{3}{14}$ of the pitcher. What fraction of the pitcher do you and your friend drink? *(Section 2.2)*

17.

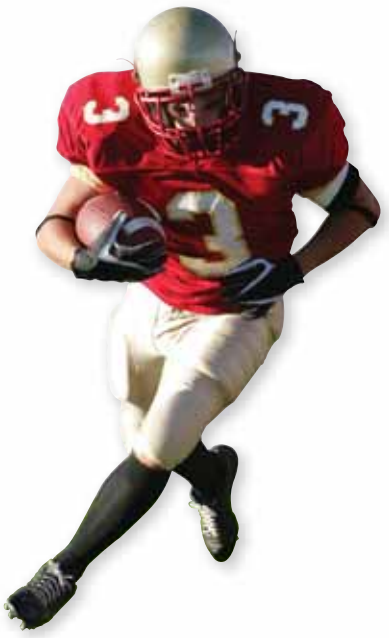

FOOTBALL The table shows the statistics of a running back in a football game. Did he gain more than 50 yards total? Explain. *(Section 2.2)*

Quarter	1	2	3	4	Total
Yards	$-8\frac{1}{2}$	23	$42\frac{1}{2}$	$-2\frac{1}{4}$	?

2.3 Subtracting Rational Numbers

Essential Question How can you use what you know about subtracting integers to subtract rational numbers?

1 ACTIVITY: Subtracting Rational Numbers

Work with a partner. Use a number line to find the difference.

a.

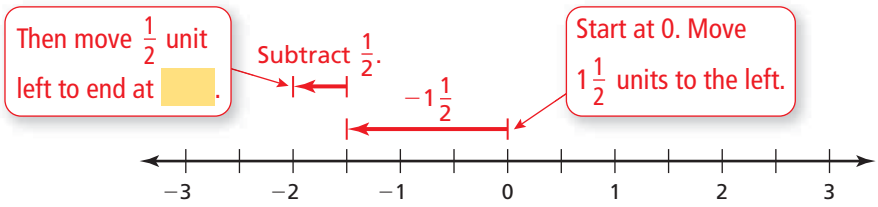

$-1\frac{1}{2} - \frac{1}{2}$

So, $-1\frac{1}{2} - \frac{1}{2} =$ ____.

b. $\frac{6}{10} - 1\frac{3}{10}$

c. $-1\frac{1}{4} - 1\frac{3}{4}$

d. $-1.9 - 0.8$

e. $0.2 - 0.7$

2 ACTIVITY: Finding Distances on a Number Line

Work with a partner.

a.

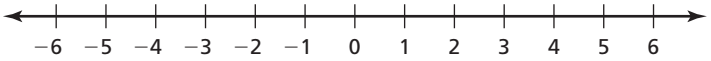

Plot -3 and 2 on the number line. Then find $-3 - 2$ and $2 - (-3)$. What do you notice about your results?

b.

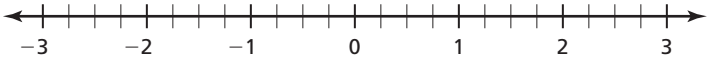

Plot $\frac{3}{4}$ and 1 on the number line. Then find $\frac{3}{4} - 1$ and $1 - \frac{3}{4}$. What do you notice about your results?

c. Choose any two points a and b on a number line. Find the values of $a - b$ and $b - a$. What do the absolute values of these differences represent? Is this true for any pair of rational numbers? Explain.

Rational Numbers

In this lesson, you will

- subtract rational numbers.
- solve real-life problems.

3 ACTIVITY: Financial Literacy

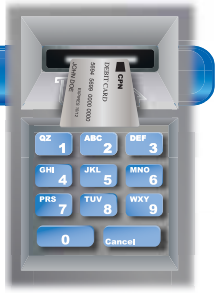

Work with a partner. The table shows the balance in a checkbook.

- Black numbers are amounts added to the account.
- Red numbers are amounts taken from the account.

Date	Check #	Transaction	Amount	Balance
--	--	Previous balance	--	100.00
1/02/2013	124	Groceries	34.57	
1/07/2013		Check deposit	875.50	
1/11/2013		ATM withdrawal	40.00	
1/14/2013	125	Electric company	78.43	
1/17/2013		Music store	10.55	
1/18/2013	126	Shoes	47.21	
1/22/2013		Check deposit	125.00	
1/24/2013		Interest	2.12	
1/25/2013	127	Cell phone	59.99	
1/26/2013	128	Clothes	65.54	
1/30/2013	129	Cable company	75.00	

Math Practice

Interpret Results

What does your answer represent? Does your answer make sense?

You can find the balance in the **second row** two different ways.

$100.00 - 34.57 = 65.43$ Subtract 34.57 from 100.00.

$100.00 + (-34.57) = 65.43$ Add –34.57 to 100.00.

a. Copy the table. Then complete the balance column.

b. How did you find the balance in the **twelfth row**?

c. Use a different way to find the balance in part (b).

What Is Your Answer?

4. **IN YOUR OWN WORDS** How can you use what you know about subtracting integers to subtract rational numbers?

5. Give two real-life examples of subtracting rational numbers that are not integers.

Practice Use what you learned about subtracting rational numbers to complete Exercises 3–5 on page 62.

2.3 Lesson

Check It Out
Lesson Tutorials
BigIdeasMath.com

Key Idea

Subtracting Rational Numbers

Words To subtract rational numbers, use the same rules for signs as you used for integers.

Numbers $\frac{2}{5} - \left(-\frac{1}{5}\right) = \frac{2}{5} + \frac{1}{5} = \frac{2+1}{5} = \frac{3}{5}$

EXAMPLE 1 Subtracting Rational Numbers

Find $-4\frac{1}{7} - \left(-\frac{6}{7}\right)$.

Estimate $-4 - (-1) = -3$

$-4\frac{1}{7} - \left(-\frac{6}{7}\right) = -4\frac{1}{7} + \frac{6}{7}$ Add the opposite of $-\frac{6}{7}$.

$= -\frac{29}{7} + \frac{6}{7}$ Write the mixed number as an improper fraction.

$= \frac{-29+6}{7}$ Write the sum of the numerators over the common denominator.

$= \frac{-23}{7}$ Add.

$= -3\frac{2}{7}$ Write the improper fraction as a mixed number.

The difference is $-3\frac{2}{7}$.

Reasonable? $-3\frac{2}{7} \approx -3$ ✓

EXAMPLE 2 Subtracting Rational Numbers

Find 12.8 − 21.6.

$12.8 - 21.6 = 12.8 + (-21.6)$ Add the opposite of 21.6.

$= -8.8$ $|-21.6| > |12.8|$. So, subtract $|12.8|$ from $|-21.6|$.

Use the sign of -21.6.

The difference is -8.8.

On Your Own

Now You're Ready
Exercises 3–11

1. $\frac{1}{3} - \left(-\frac{1}{3}\right)$
2. $-3\frac{1}{3} - \frac{5}{6}$
3. $4\frac{1}{2} - 5\frac{1}{4}$
4. $-8.4 - 6.7$
5. $-20.5 - (-20.5)$
6. $0.41 - (-0.07)$

The distance between any two numbers on a number line is the absolute value of the difference of the numbers.

EXAMPLE 3

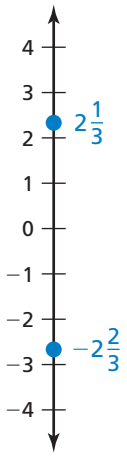

Finding Distances Between Numbers on a Number Line

Find the distance between the two numbers on the number line.

To find the distance between the numbers, first find the difference of the numbers.

$$-2\frac{2}{3} - 2\frac{1}{3} = -2\frac{2}{3} + \left(-2\frac{1}{3}\right) \quad \text{Add the opposite of } 2\frac{1}{3}.$$

$$= -\frac{8}{3} + \left(-\frac{7}{3}\right) \quad \text{Write the mixed numbers as improper fractions.}$$

$$= \frac{-15}{3} \quad \text{Add.}$$

$$= -5 \quad \text{Simplify.}$$

Because $|-5| = 5$, the distance between $-2\frac{2}{3}$ and $2\frac{1}{3}$ is 5.

EXAMPLE 4

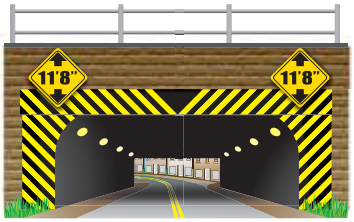

Real-Life Application

Clearance: 11 ft 8 in.

In the water, the bottom of a boat is 2.1 feet below the surface, and the top of the boat is 8.7 feet above it. Towed on a trailer, the bottom of the boat is 1.3 feet above the ground. Can the boat and trailer pass under the bridge?

Step 1: Find the height h of the boat.

$$h = 8.7 - (-2.1) \quad \text{Subtract the lowest point from the highest point.}$$

$$= 8.7 + 2.1 \quad \text{Add the opposite of } -2.1.$$

$$= 10.8 \quad \text{Add.}$$

Step 2: Find the height t of the boat and trailer.

$$t = 10.8 + 1.3 \quad \text{Add the trailer height to the boat height.}$$

$$= 12.1 \quad \text{Add.}$$

Because 12.1 feet is greater than 11 feet 8 inches, the boat and trailer cannot pass under the bridge.

On Your Own

Now You're Ready
Exercises 13–15

7. Find the distance between -7.5 and -15.3 on a number line.
8. **WHAT IF?** In Example 4, the clearance is 12 feet 1 inch. Can the boat and trailer pass under the bridge?

2.3 Exercises

Check It Out
Help with Homework
BigIdeasMath.com

Vocabulary and Concept Check

1. **WRITING** Explain how to find the difference $-\frac{4}{5} - \frac{3}{5}$.

2. **WHICH ONE DOESN'T BELONG?** Which expression does *not* belong with the other three? Explain your reasoning.

$-\frac{5}{8} - \frac{3}{4}$ $\quad$ $-\frac{3}{4} + \frac{5}{8}$ $\quad$ $-\frac{5}{8} + \left(-\frac{3}{4}\right)$ $\quad$ $-\frac{3}{4} - \frac{5}{8}$

Practice and Problem Solving

Subtract. Write fractions in simplest form.

1 2 3. $\frac{5}{8} - \left(-\frac{7}{8}\right)$ $\quad$ 4. $-1\frac{1}{3} - 1\frac{2}{3}$ $\quad$ 5. $-1 - 2.5$

6. $-5 - \frac{5}{3}$ $\quad$ 7. $-8\frac{3}{8} - 10\frac{1}{6}$ $\quad$ 8. $-\frac{1}{2} - \left(-\frac{5}{9}\right)$

9. $5.5 - 8.1$ $\quad$ 10. $-7.34 - (-5.51)$ $\quad$ 11. $6.673 - (-8.29)$

12. **ERROR ANALYSIS** Describe and correct the error in finding the difference.

$$\frac{3}{4} - \frac{9}{2} = \frac{3-9}{4-2} = \frac{-6}{2} = -3$$

Find the distance between the two numbers on a number line.

3 13. $-2\frac{1}{2}, -5\frac{3}{4}$ $\quad$ 14. $-2.2, 8.4$ $\quad$ 15. $-7, -3\frac{2}{3}$

16. **SPORTS DRINK** Your sports drink bottle is $\frac{5}{6}$ full. After practice, the bottle is $\frac{3}{8}$ full. Write the difference of the amounts after practice and before practice.

17.

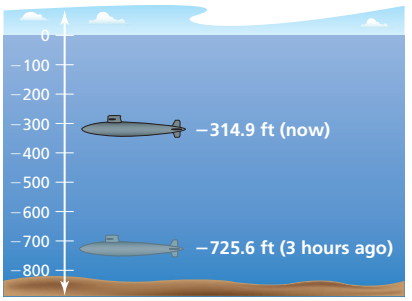

SUBMARINE The figure shows the depths of a submarine.

   a. Find the vertical distance traveled by the submarine.

   b. Find the mean hourly vertical distance traveled by the submarine.

Evaluate.

18. $2\frac{1}{6} - \left(-\frac{8}{3}\right) + \left(-4\frac{7}{9}\right)$ $\quad$ 19. $6.59 + (-7.8) - (-2.41)$ $\quad$ 20. $-\frac{12}{5} + \left|-\frac{13}{6}\right| + \left(-3\frac{2}{3}\right)$

21. **REASONING** When is the difference of two decimals an integer? Explain.

22.

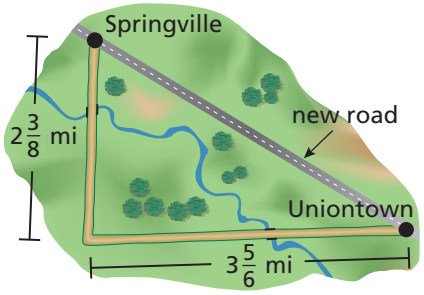

RECIPE A cook has $2\frac{2}{3}$ cups of flour. A recipe calls for $2\frac{3}{4}$ cups of flour. Does the cook have enough flour? If not, how much more flour is needed?

23. **ROADWAY** A new road that connects Uniontown to Springville is $4\frac{1}{3}$ miles long. What is the change in distance when using the new road instead of the dirt roads?

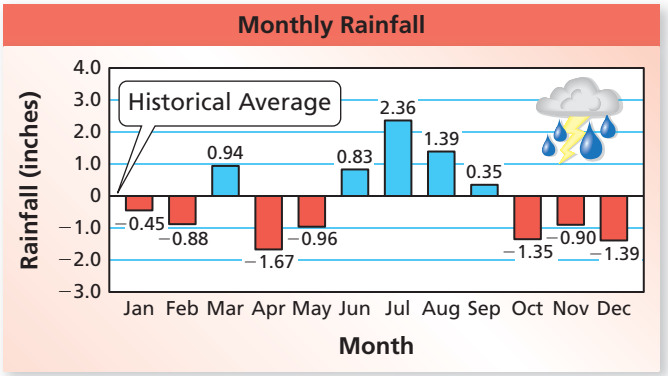

RAINFALL **In Exercises 24–26, the bar graph shows the differences in a city's rainfall from the historical average.**

24. What is the difference in rainfall between the wettest and the driest months?

25. Find the sum of the differences for the year.

26. What does the sum in Exercise 25 tell you about the rainfall for the year?

27. **OPEN-ENDED** Write two different pairs of negative decimals, x and y, that make the statement $x - y = 0.6$ true.

REASONING **Tell whether the difference between the two numbers is *always*, *sometimes*, or *never* positive. Explain your reasoning.**

28. two negative fractions

29. a positive decimal and a negative decimal

30. **Structure** Fill in the blanks to make the solution correct.

$$5.\square 4 - (\square .8\square) = -3.61$$

Fair Game Review What you learned in previous grades & lessons

Evaluate. *(Skills Review Handbook)*

31. 5.2×6.9

32. $7.2 \div 2.4$

33. $2\frac{2}{3} \times 3\frac{1}{4}$

34. $9\frac{4}{5} \div 3\frac{1}{2}$

35. **MULTIPLE CHOICE** A sports store has 116 soccer balls. Over 6 months, it sells 8 soccer balls per month. How many soccer balls are in inventory at the end of the 6 months? *(Section 1.3 and Section 1.4)*

Ⓐ -48 Ⓑ 48 Ⓒ 68 Ⓓ 108

2.4 Multiplying and Dividing Rational Numbers

Essential Question Why is the product of two negative rational numbers positive?

In Section 1.4, you used a table to see that the product of two negative integers is a positive integer. In this activity, you will find that same result another way.

1 ACTIVITY: Showing $(-1)(-1) = 1$

Work with a partner. How can you show that $(-1)(-1) = 1$?

From the Additive Inverse Property, you know that $1 + (-1) = 0$. If you can show that $(-1)(-1) + (-1) = 0$ is true, then you have shown that $(-1)(-1) = 1$.

Justify each step.

$$(-1)(-1) + (-1) = (-1)(-1) + 1(-1)$$

$$= (-1)[(-1) + 1]$$

$$= (-1)0$$

$$= 0$$

So, $(-1)(-1) = 1$.

2 ACTIVITY: Multiplying by -1

Work with a partner.

a. Graph each number below on three different number lines. Then multiply each number by -1 and graph the product on the appropriate number line.

2 $\qquad$ 8 $\qquad$ -1

b. How does multiplying by -1 change the location of the points in part (a)? What is the relationship between the number and the product?

c. Graph each number below on three different number lines. Where do you think the points will be after multiplying by -1? Plot the points. Explain your reasoning.

$\frac{1}{2}$ $\qquad$ 2.5 $\qquad$ $-\frac{5}{2}$

d. What is the relationship between a rational number $-a$ and the product $-1(a)$? Explain your reasoning.

Rational Numbers

In this lesson, you will

- multiply and divide rational numbers.
- solve real-life problems.

3 ACTIVITY: Understanding the Product of Rational Numbers

Work with a partner. Let *a* and *b* be positive rational numbers.

a. Because a and b are positive, what do you know about $-a$ and $-b$?

b. Justify each step.

$$(-a)(-b) = (-1)(a)(-1)(b)$$

$$= (-1)(-1)(a)(b)$$

$$= (1)(a)(b)$$

$$= ab$$

c. Because a and b are positive, what do you know about the product ab?

d. What does this tell you about products of rational numbers? Explain.

4 ACTIVITY: Writing a Story

Work with a partner. Write a story that uses addition, subtraction, multiplication, or division of rational numbers.

- At least one of the numbers in the story has to be negative and *not* an integer.
- Draw pictures to help illustrate what is happening in the story.
- Include the solution of the problem in the story.

Math Practice

Specify Units
What units are in your story?

If you are having trouble thinking of a story, here are some common uses of negative numbers:

- A profit of $-\$15$ is a loss of $\$15$.
- An elevation of -100 feet is a depth of 100 feet below sea level.
- A gain of -5 yards in football is a loss of 5 yards.
- A score of -4 in golf is 4 strokes under par.

What Is Your Answer?

5. **IN YOUR OWN WORDS** Why is the product of two negative rational numbers positive?

6. **PRECISION** Show that $(-2)(-3) = 6$.

7. How can you show that the product of a negative rational number and a positive rational number is negative?

Practice Use what you learned about multiplying rational numbers to complete Exercises 7–9 on page 68.

2.4 Lesson

Check It Out
Lesson Tutorials
BigIdeasMath.com

Key Idea

Multiplying and Dividing Rational Numbers

Words To multiply or divide rational numbers, use the same rules for signs as you used for integers.

Numbers $-\frac{2}{7} \cdot \frac{1}{3} = \frac{-2 \cdot 1}{7 \cdot 3} = \frac{-2}{21} = -\frac{2}{21}$

$-\frac{1}{2} \div \frac{4}{9} = \frac{-1}{2} \cdot \frac{9}{4} = \frac{-1 \cdot 9}{2 \cdot 4} = \frac{-9}{8} = -\frac{9}{8}$

Remember

The *reciprocal* of $\frac{a}{b}$ is $\frac{b}{a}$.

EXAMPLE 1 Dividing Rational Numbers

Find $-5\frac{1}{5} \div 2\frac{1}{3}$.

Estimate $-5 \div 2 = -2\frac{1}{2}$

$-5\frac{1}{5} \div 2\frac{1}{3} = -\frac{26}{5} \div \frac{7}{3}$ Write mixed numbers as improper fractions.

$= \frac{-26}{5} \cdot \frac{3}{7}$ Multiply by the reciprocal of $\frac{7}{3}$.

$= \frac{-26 \cdot 3}{5 \cdot 7}$ Multiply the numerators and the denominators.

$= \frac{-78}{35}$, or $-2\frac{8}{35}$ Simplify.

The quotient is $-2\frac{8}{35}$.

Reasonable? $-2\frac{8}{35} \approx -2\frac{1}{2}$ ✓

EXAMPLE 2 Multiplying Rational Numbers

Find $-2.5 \cdot 3.6$.

$$\begin{array}{r} -2.5 \\ \times\ 3.6 \\ \hline 1\,5\,0 \\ 7\,5\,0 \\ \hline -9.0\,0 \end{array}$$

The decimals have different signs.

The product is negative.

The product is -9.

EXAMPLE 3 Multiplying More Than Two Rational Numbers

Find $-\frac{1}{7} \cdot \left[\frac{4}{5} \cdot (-7)\right]$.

You can use properties of multiplication to make the product easier to find.

$$-\frac{1}{7} \cdot \left[\frac{4}{5} \cdot (-7)\right] = -\frac{1}{7} \cdot \left(-7 \cdot \frac{4}{5}\right)$$ Commutative Property of Multiplication

$$= -\frac{1}{7} \cdot (-7) \cdot \frac{4}{5}$$ Associative Property of Multiplication

$$= 1 \cdot \frac{4}{5}$$ Multiplicative Inverse Property

$$= \frac{4}{5}$$ Multiplication Property of One

The product is $\frac{4}{5}$.

On Your Own

Now You're Ready
Exercises 10–30

Multiply or divide. Write fractions in simplest form.

1. $-\frac{6}{5} \div \left(-\frac{1}{2}\right)$
2. $\frac{1}{3} \div \left(-2\frac{2}{3}\right)$
3. $1.8(-5.1)$
4. $-6.3(-0.6)$
5. $-\frac{2}{3} \cdot 7\frac{7}{8} \cdot \frac{3}{2}$
6. $-7.2 \cdot 0.1 \cdot (-100)$

EXAMPLE 4 Real-Life Application

Account Positions

Stock	Original Value	Current Value	Change
A	600.54	420.15	−180.39
B	391.10	518.38	127.28
C	380.22	99.70	−280.52

An investor owns Stocks A, B, and C. What is the mean change in the value of the stocks?

$$\text{mean} = \frac{-180.39 + 127.28 + (-280.52)}{3} = \frac{-333.63}{3} = -111.21$$

The mean change in the value of the stocks is −$111.21.

On Your Own

7. **WHAT IF?** The change in the value of Stock D is $568.23. What is the mean change in the value of the four stocks?

2.4 Exercises

Check It Out
Help with Homework
BigIdeasMath.com

Vocabulary and Concept Check

1. **WRITING** How is multiplying and dividing rational numbers similar to multiplying and dividing integers?

2. **NUMBER SENSE** Find the reciprocal of $-\frac{2}{5}$.

Tell whether the expression is *positive* or *negative* without evaluating.

3. $-\frac{3}{10} \times \left(-\frac{8}{15}\right)$
4. $1\frac{1}{2} \div \left(-\frac{1}{4}\right)$
5. -6.2×8.18
6. $\frac{-8.16}{-2.72}$

Practice and Problem Solving

Multiply.

7. $-1\left(\frac{4}{5}\right)$
8. $-1\left(-3\frac{1}{2}\right)$
9. $-0.25(-1)$

Divide. Write fractions in simplest form.

1 10. $-\frac{7}{10} \div \frac{2}{5}$
11. $\frac{1}{4} \div \left(-\frac{3}{8}\right)$
12. $-\frac{8}{9} \div \left(-\frac{8}{9}\right)$
13. $-\frac{1}{5} \div 20$
14. $-2\frac{4}{5} \div (-7)$
15. $-10\frac{2}{7} \div \left(-4\frac{4}{11}\right)$
16. $-9 \div 7.2$
17. $8 \div 2.2$
18. $-3.45 \div (-15)$
19. $-0.18 \div 0.03$
20. $8.722 \div (-3.56)$
21. $12.42 \div (-4.8)$

Multiply. Write fractions in simplest form.

2 3 22. $-\frac{1}{4} \times \left(-\frac{4}{3}\right)$
23. $\frac{5}{6}\left(-\frac{8}{15}\right)$
24. $-2\left(-1\frac{1}{4}\right)$
25. $-3\frac{1}{3} \cdot \left(-2\frac{7}{10}\right)$
26. $0.4 \times (-0.03)$
27. $-0.05 \times (-0.5)$
28. $-8(0.09)(-0.5)$
29. $\frac{5}{6} \cdot \left(-4\frac{1}{2}\right) \cdot \left(-2\frac{1}{5}\right)$
30. $\left(-1\frac{2}{3}\right)^3$

ERROR ANALYSIS **Describe and correct the error.**

31. ✗ $-2.2 \times 3.7 = 8.14$

32. ✗ $-\frac{1}{4} \div \frac{3}{2} = -\frac{4}{1} \times \frac{3}{2} = -\frac{12}{2} = -6$

33.

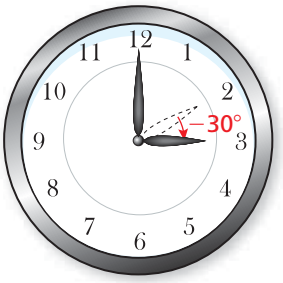

HOUR HAND The hour hand of a clock moves $-30°$ every hour. How many degrees does it move in $2\frac{1}{5}$ hours?

34. **SUNFLOWER SEEDS** How many 0.75-pound packages can you make with 6 pounds of sunflower seeds?

Evaluate.

35. $-4.2 + 8.1 \times (-1.9)$

36. $2.85 - 6.2 \div 2^2$

37. $-3.64 \cdot |-5.3| - 1.5^3$

38. $1\frac{5}{9} \div \left(-\frac{2}{3}\right) + \left(-2\frac{3}{5}\right)$

39. $-3\frac{3}{4} \times \frac{5}{6} - 2\frac{1}{3}$

40. $\left(-\frac{2}{3}\right)^2 - \frac{3}{4}\left(2\frac{1}{3}\right)$

41. **OPEN-ENDED** Write two fractions whose product is $-\frac{3}{5}$.

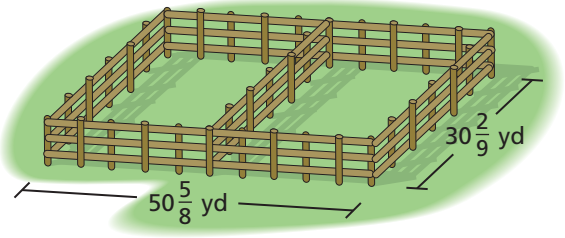

42. **FENCING** A farmer needs to enclose two adjacent rectangular pastures. How much fencing does the farmer need?

43. **GASOLINE** A 14.5-gallon gasoline tank is $\frac{3}{4}$ full. How many gallons will it take to fill the tank?

STEM VIDEO

44. **PRECISION** A section of a boardwalk is made using 15 boards. Each board is $9\frac{1}{4}$ inches wide. The total width of the section is 144 inches. The spacing between each board is equal. What is the width of the spacing between each board?

45. **RUNNING** The table shows the changes in the times (in seconds) of four teammates. What is the mean change?

Teammate	Change
1	-2.43
2	-1.85
3	0.61
4	-1.45

46. Critical Thinking The daily changes in the barometric pressure for four days are -0.05, 0.09, -0.04, and -0.08 inches.

a. What is the mean change?

b. The mean change after five days is -0.01 inch. What is the change on the fifth day? Explain.

Fair Game Review What you learned in previous grades & lessons

Add or subtract. *(Section 2.2 and Section 2.3)*

47. $-6.2 + 4.7$

48. $-8.1 - (-2.7)$

49. $\frac{9}{5} - \left(-2\frac{7}{10}\right)$

50. $-4\frac{5}{6} + \left(-3\frac{4}{9}\right)$

51.

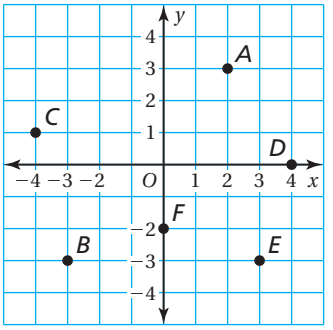

MULTIPLE CHOICE What are the coordinates of the point in Quadrant IV? *(Skills Review Handbook)*

Ⓐ $(-4, 1)$ Ⓑ $(-3, -3)$

Ⓒ $(0, -2)$ Ⓓ $(3, -3)$

2.3–2.4 Quiz

Check It Out
Progress Check
BigIdeasMath.com

Subtract. Write fractions in simplest form. *(Section 2.3)*

1. $\frac{2}{7} - \left(\frac{6}{7}\right)$

2. $\frac{12}{7} - \left(-\frac{2}{9}\right)$

3. $9.1 - 12.9$

4. $5.647 - (-9.24)$

Find the distance between the two numbers on the number line. *(Section 2.3)*

5.

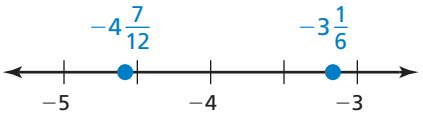

6.

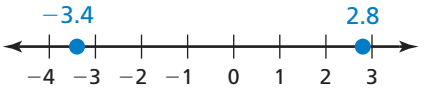

Divide. Write fractions in simplest form. *(Section 2.4)*

7. $\frac{2}{3} \div \left(-\frac{5}{6}\right)$

8. $-8\frac{5}{9} \div \left(-1\frac{4}{7}\right)$

9. $-8.4 \div 2.1$

10. $32.436 \div (-4.24)$

Multiply. Write fractions in simplest form. *(Section 2.4)*

11. $\frac{5}{8} \times \left(-\frac{4}{15}\right)$

12. $-2\frac{3}{8} \times \frac{8}{5}$

13. $-9.4 \times (-4.7)$

14. $-100(-0.6)(0.01)$

15. **PARASAILING** A parasail is at 200.6 feet above the water. After 5 minutes, the parasail is at 120.8 feet above the water. What is the change in height of the parasail? *(Section 2.3)*

16.

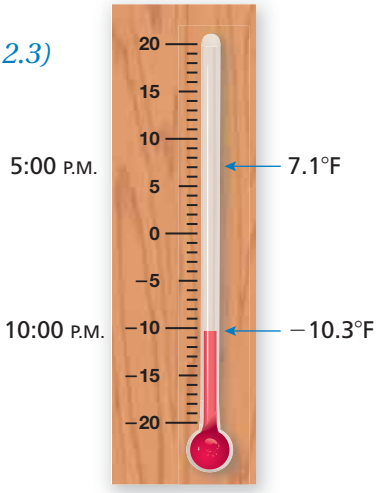

TEMPERATURE Use the thermometer shown. How much did the temperature drop from 5:00 P.M. to 10:00 P.M.? *(Section 2.3)*

17. **LATE FEES** You were overcharged \$4.52 on your cell phone bill 3 months in a row. The cell phone company says that it will add −\$4.52 to your next bill for each month you were overcharged. On the next bill, you see an adjustment of −13.28. Is this amount correct? Explain. *(Section 2.4)*

18. **CASHEWS** How many $1\frac{1}{4}$-pound packages can you make with $7\frac{1}{2}$ pounds of cashews? *(Section 2.4)*

2 Chapter Review

Check It Out
Vocabulary Help
BigIdeasMath.com

Review Key Vocabulary

rational number, *p. 46*
terminating decimal, *p. 46*
repeating decimal, *p. 46*

Review Examples and Exercises

2.1 Rational Numbers *(pp. 44–49)*

a. Write $4\frac{3}{5}$ as a decimal.

Notice that $4\frac{3}{5} = \frac{23}{5}$.

Divide 23 by 5.

$$\begin{array}{r} 4.6 \\ 5\overline{)23.0} \\ -\ 20 \\ \hline 3\,0 \\ -\ 3\,0 \\ \hline 0 \end{array}$$

The remainder is 0. So, it is a terminating decimal.

So, $4\frac{3}{5} = 4.6$.

b. Write -0.14 as a fraction in simplest form.

$-0.14 = -\frac{14}{100}$

Write the digits after the decimal point in the numerator.

The last digit is in the hundredths place. So, use 100 in the denominator.

$= -\frac{7}{50}$

Simplify.

Exercises

Write the rational number as a decimal.

1. $-\frac{8}{15}$ **2.** $\frac{5}{8}$ **3.** $-\frac{13}{6}$ **4.** $1\frac{7}{16}$

Write the decimal as a fraction or a mixed number in simplest form.

5. -0.6 **6.** -0.35 **7.** -5.8 **8.** 24.23

2.2 Adding Rational Numbers *(pp. 50–55)*

Find $-\frac{7}{2} + \frac{5}{4}$.

$$-\frac{7}{2} + \frac{5}{4} = \frac{-14}{4} + \frac{5}{4}$$ Rewrite using the LCD (least common denominator).

$$= \frac{-14 + 5}{4}$$ Write the sum of the numerators over the common denominator.

$$= \frac{-9}{4}$$ Add.

$$= -2\frac{1}{4}$$ Write the improper fraction as a mixed number.

The sum is $-2\frac{1}{4}$.

Exercises

Add. Write fractions in simplest form.

9. $\frac{9}{10} + \left(-\frac{4}{5}\right)$ **10.** $-4\frac{5}{9} + \frac{8}{9}$ **11.** $-1.6 + (-2.4)$

2.3 Subtracting Rational Numbers *(pp. 58–63)*

Find $-4\frac{2}{5} - \left(-\frac{3}{5}\right)$.

$$-4\frac{2}{5} - \left(-\frac{3}{5}\right) = -4\frac{2}{5} + \frac{3}{5}$$ Add the opposite of $-\frac{3}{5}$.

$$= -\frac{22}{5} + \frac{3}{5}$$ Write the mixed number as an improper fraction.

$$= \frac{-22 + 3}{5}$$ Write the sum of the numerators over the common denominator.

$$= \frac{-19}{5}, \text{ or } -3\frac{4}{5}$$ Simplify.

The difference is $-3\frac{4}{5}$.

Exercises

Subtract. Write fractions in simplest form.

12. $-\frac{5}{12} - \frac{3}{10}$ **13.** $3\frac{3}{4} - \frac{7}{8}$ **14.** $3.8 - (-7.45)$

15. **TURTLE** A turtle is $20\frac{5}{6}$ inches below the surface of a pond. It dives to a depth of $32\frac{1}{4}$ inches. What is the change in the turtle's position?

2.4 Multiplying and Dividing Rational Numbers *(pp. 64–69)*

a. Find $-4\frac{1}{6} \div 1\frac{1}{3}$.

$$-4\frac{1}{6} \div 1\frac{1}{3} = -\frac{25}{6} \div \frac{4}{3}$$ Write mixed numbers as improper fractions.

$$= \frac{-25}{6} \cdot \frac{3}{4}$$ Multiply by the reciprocal of $\frac{4}{3}$.

$$= \frac{-25 \cdot 3}{6 \cdot 4}$$ Multiply the numerators and the denominators.

$$= \frac{-25}{8}, \text{ or } -3\frac{1}{8}$$ Simplify.

The quotient is $-3\frac{1}{8}$.

b. Find $-1.6 \cdot 2.4$.

$$\begin{array}{r} -1.6 \\ \times\ 2.4 \\ \hline 64 \\ 320 \\ \hline -3.84 \end{array}$$

The decimals have different signs.

The product is negative.

The product is -3.84.

Exercises

Divide. Write fractions in simplest form.

16. $\frac{9}{10} \div \left(-\frac{6}{5}\right)$ **17.** $-\frac{4}{11} \div \frac{2}{7}$ **18.** $6.4 \div (-3.2)$ **19.** $-15.4 \div (-2.5)$

Multiply. Write fractions in simplest form.

20. $-\frac{4}{9}\left(-\frac{7}{9}\right)$ **21.** $\frac{8}{15}\left(-\frac{2}{3}\right)$ **22.** $-5.9(-9.7)$

23. $4.5(-5.26)$ **24.** $-\frac{2}{3} \cdot \left(2\frac{1}{2}\right) \cdot (-3)$ **25.** $-1.6 \cdot (0.5) \cdot (-20)$

26.

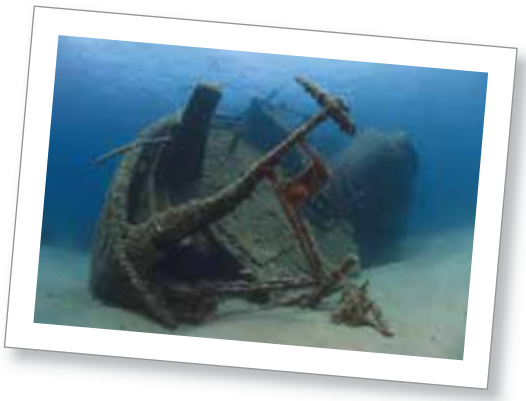

SUNKEN SHIP The elevation of a sunken ship is -120 feet. Your elevation is $\frac{5}{8}$ of the ship's elevation. What is your elevation?

2 Chapter Test

Check It Out
Test Practice
BigIdeasMath.com

Write the rational number as a decimal.

1. $\frac{7}{40}$ **2.** $-\frac{1}{9}$ **3.** $-\frac{21}{16}$ **4.** $\frac{36}{5}$

Write the decimal as a fraction or a mixed number in simplest form.

5. -0.122 **6.** 0.33 **7.** -4.45 **8.** -7.09

Add or subtract. Write fractions in simplest form.

9. $-\frac{4}{9} + \left(-\frac{23}{18}\right)$ **10.** $\frac{17}{12} - \left(-\frac{1}{8}\right)$ **11.** $9.2 + (-2.8)$ **12.** $2.86 - 12.1$

Multiply or divide. Write fractions in simplest form.

13. $3\frac{9}{10} \times \left(-\frac{8}{3}\right)$ **14.** $-1\frac{5}{6} \div 4\frac{1}{6}$

15. $-4.4 \times (-6.02)$ **16.** $-5 \div 1.5$

17. $-\frac{3}{5} \cdot \left(2\frac{2}{7}\right) \cdot \left(-3\frac{3}{4}\right)$ **18.** $-6 \cdot (-0.05) \cdot (-0.4)$

19. **ALMONDS** How many 2.25-pound containers can you make with 24.75 pounds of almonds?

20. **FISH** The elevation of a fish is -27 feet.

a. The fish decreases its elevation by 32 feet, and then increases its elevation by 14 feet. What is its new elevation?

b. Your elevation is $\frac{2}{5}$ of the fish's new elevation. What is your elevation?

21.

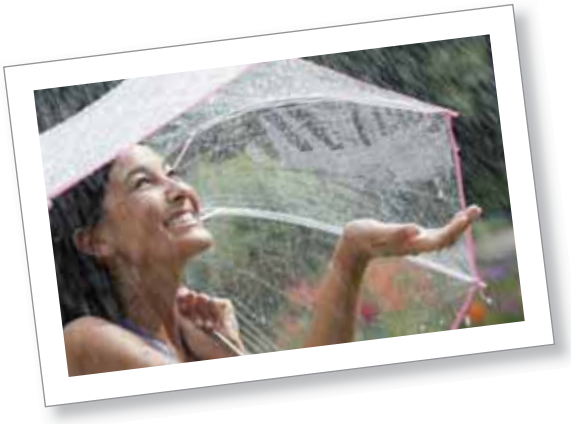

RAINFALL The table shows the rainfall (in inches) for three months compared to the yearly average. Is the total rainfall for the three-month period greater than or less than the yearly average? Explain.

November	December	January
-0.86	2.56	-1.24

22. **BANK ACCOUNTS** Bank Account A has \$750.92, and Bank Account B has \$675.44. Account A changes by –\$216.38, and Account B changes by $-$\$168.49. Which account has the greater balance? Explain.

2 Cumulative Assessment

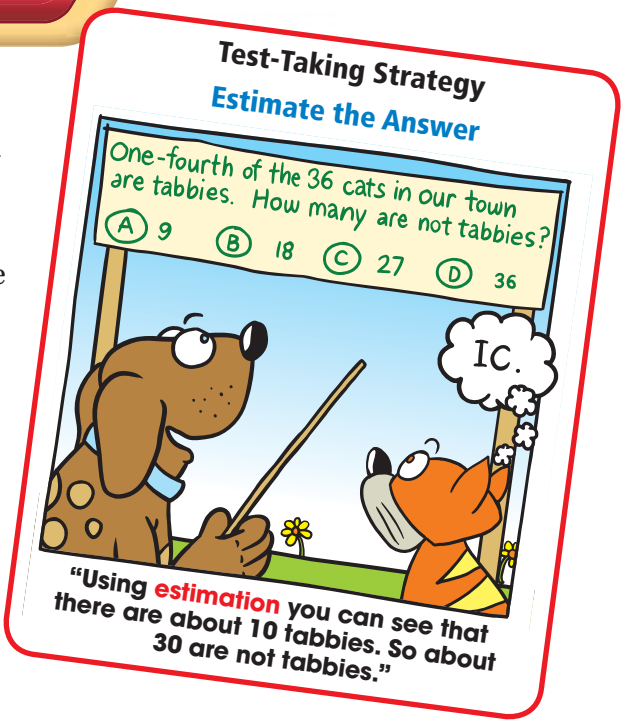

1. When José and Sean were each 5 years old, José was $1\frac{1}{2}$ inches taller than Sean. José grew at an average rate of $2\frac{3}{4}$ inches per year from the time that he was 5 years old until the time he was 13 years old. José was 63 inches tall when he was 13 years old. How tall was Sean when he was 5 years old?

A. $39\frac{1}{2}$ in.

B. $42\frac{1}{2}$ in.

C. $44\frac{3}{4}$ in.

D. $47\frac{3}{4}$ in.

2. Which expression represents a positive integer?

F. -6^2

G. $(-3)^3$

H. $(-5)^2$

I. -2^3

3. What is the missing number in the sequence below?

$$\frac{9}{16},\ -\frac{9}{8},\ \frac{9}{4},\ -\frac{9}{2},\ 9,\ \_\_\_\_$$

4. What is the value of the expression below?

$$|-2-(-2.5)|$$

A. -4.5

B. -0.5

C. 0.5

D. 4.5

5.

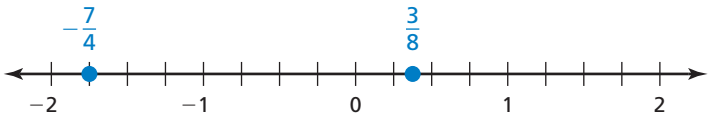

What is the distance between the two numbers on the number line?

F. $-2\frac{1}{8}$

G. $-1\frac{3}{8}$

H. $1\frac{3}{8}$

I. $2\frac{1}{8}$

6. Sandra was evaluating an expression in the box below.

$$-4\frac{3}{4} \div 2\frac{1}{5} = -\frac{19}{4} \div \frac{11}{5}$$
$$= \frac{-4}{19} \cdot \frac{5}{11}$$
$$= \frac{-4 \cdot 5}{19 \cdot 11}$$
$$= \frac{-20}{209}$$

What should Sandra do to correct the error that she made?

A. Rewrite $-\frac{19}{4}$ as $-\frac{4}{19}$ and multiply by $\frac{11}{5}$.

B. Rewrite $\frac{11}{5}$ as $\frac{5}{11}$ and multiply by $-\frac{19}{4}$.

C. Rewrite $\frac{11}{5}$ as $-\frac{5}{11}$ and multiply by $-\frac{19}{4}$.

D. Rewrite $-4\frac{3}{4}$ as $-\frac{13}{4}$ and multiply by $\frac{5}{11}$.

7. What is the value of the expression below when $q = -2$, $r = -12$, and $s = 8$?

$$\frac{-q^2 - r}{s}$$

F. -2

G. -1

H. 1

I. 2

8.

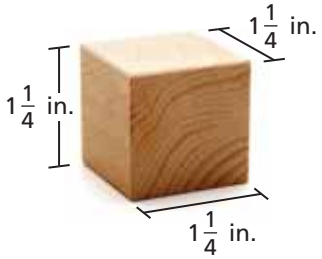

You are stacking wooden blocks with the dimensions shown below. How many blocks do you need to stack to build a block tower that is $7\frac{1}{2}$ inches tall?

9. What is the area of a triangle with a base length of $2\frac{1}{2}$ inches and a height of 2 inches?

A. $2\frac{1}{4}$ in.^{2}

B. $2\frac{1}{2}$ in.^{2}

C. $4\frac{1}{2}$ in.^{2}

D. 5 in.^{2}

10. What is the value of the expression below?

$$\frac{-4^2 - (-2)^3}{4}$$

F. -6

G. -2

H. 2

I. 6

11.

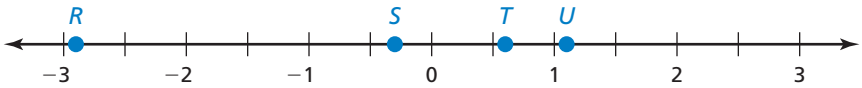

Four points are graphed on the number line below.

Think
Solve
Explain

Part A Choose the two points whose values have the greatest sum. Approximate this sum. Explain your reasoning.

Part B Choose the two points whose values have the greatest difference. Approximate this difference. Explain your reasoning.

Part C Choose the two points whose values have the greatest product. Approximate this product. Explain your reasoning.

Part D Choose the two points whose values have the greatest quotient. Approximate this quotient. Explain your reasoning.

12. What number belongs in the box to make the equation true?

$$\frac{-0.4}{\square} + 0.8 = -1.2$$

A. -1

B. -0.2

C. 0.2

D. 1